Activité 3 : Compléter les cases par Vrai/Faux

Les bipoints ont même

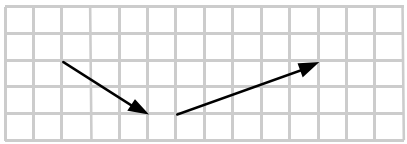			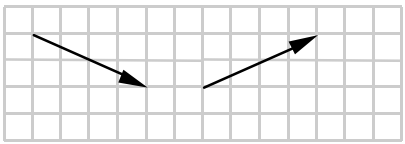			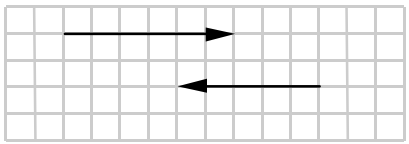		
direction	sens	longueur	direction	sens	longueur	direction	sens	longueur
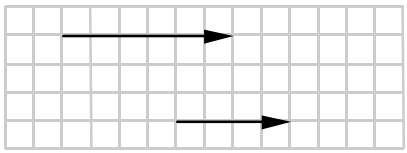			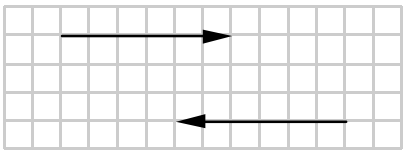			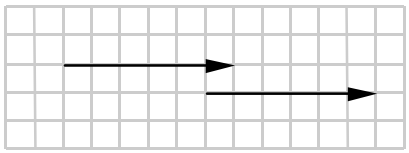		
direction	sens	longueur	direction	sens	longueur	direction	sens	longueur

Correction

Activité 2 : Compléter les cases par Vrai/Faux

Les bipoints ont même

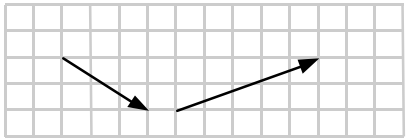			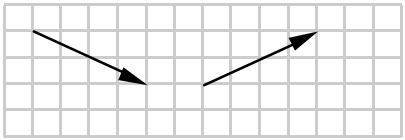			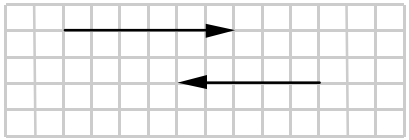		
direction	sens	longueur	direction	sens	longueur	direction	sens	longueur
F	---	F	F	---	V	V	F	F
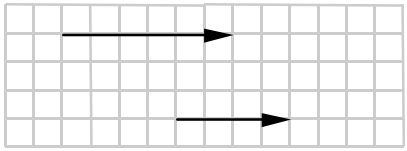			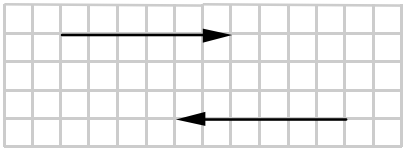			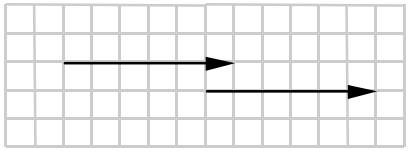		
direction	sens	longueur	direction	sens	longueur	direction	sens	longueur
V	V	F	V	F	V	V	V	V